AP® Statistics
2002 Sample Student Responses

The materials included in these files are intended for use by AP teachers for course and exam preparation in the classroom; permission for any other use must be sought from the Advanced Placement Program®. Teachers may reproduce them, in whole or in part, in limited quantities, for face-to-face teaching purposes but may not mass distribute the materials, electronically or otherwise. These materials and any copies made of them may not be resold, and the copyright notices must be retained as they appear here. This permission does not apply to any third-party copyrights contained herein.

These materials were produced by Educational Testing Service® (ETS®), which develops and administers the examinations of the Advanced Placement Program for the College Board. The College Board and Educational Testing Service (ETS) are dedicated to the principle of equal opportunity, and their programs, services, and employment policies are guided by that principle.

The College Board is a national nonprofit membership association dedicated to preparing, inspiring, and connecting students to college and opportunity. Founded in 1900, the association is composed of more than 4,200 schools, colleges, universities, and other educational organizations. Each year, the College Board serves over three million students and their parents, 22,000 high schools, and 3,500 colleges, through major programs and services in college admission, guidance, assessment, financial aid, enrollment, and teaching and learning. Among its best-known programs are the SAT®, the PSAT/NMSQT®, and the Advanced Placement Program® (AP®). The College Board is committed to the principles of equity and excellence, and that commitment is embodied in all of its programs, services, activities, and concerns.

Copyright © 2002 by College Entrance Examination Board. All rights reserved. College Board, Advanced Placement Program, AP, SAT, and the acorn logo are registered trademarks of the College Entrance Examination Board. APIEL is a trademark owned by the College Entrance Examination Board. PSAT/NMSQT is a registered trademark jointly owned by the College Entrance Examination Board and the National Merit Scholarship Corporation. Educational Testing Service and ETS are registered trademarks of Educational Testing Service.

3. There are 4 runners on the New High School team. The team is planning to participate in a race in which each runner runs a mile. The team time is the sum of the individual times for the 4 runners. Assume that the individual times of the 4 runners are all independent of each other. The individual times, in minutes, of the runners in similar races are approximately normally distributed with the following means and standard deviations.

	Mean	Standard Deviation
Runner 1	4.9	0.15
Runner 2	4.7	0.16
Runner 3	4.5	0.14
Runner 4	4.8	0.15

(a) Runner 3 thinks that he can run a mile in less than 4.2 minutes in the next race. Is this likely to happen? Explain.

$\mu = 4.5 \quad \sigma = .14$

$Z = \frac{x-\mu}{\sigma}$

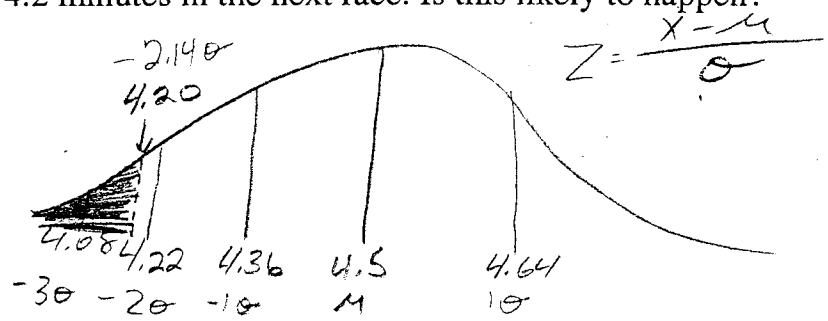

$P(x \le 4.2)$

$= P\left(Z \le \frac{4.2-4.5}{.14}\right)$

$= P(Z \le -2.14)$

$= .0162 = 1.62\%$

It is highly unlikely that runner 3 can run a mile in less than 4.2 minutes, if the mean and standard deviation given above are true of the population. Runner 3 would only be able to run a mile in less than 4.2 minutes about 1.62% of th tim

(b) The distribution of possible team times is approximately normal. What are the mean and standard deviation of this distribution?

$\mu = 4.9 + 4.7 + 4.5 + 4.8 \therefore \boxed{\mu = 18.9}$

$\sigma = \sqrt{\sigma^2}$

$\sigma^2 = (.15)^2 + (.16)^2 + (.14)^2 + (.15)^2 \therefore \sigma^2 = .0902$

$\sigma = \sqrt{.0902} \quad \boxed{\sigma = .3003}$

(c) Suppose the team's best time to date is 18.4 minutes. What is the probability that the team will beat its own best time in the next race?

$Z = \frac{x-\mu}{\sigma}$

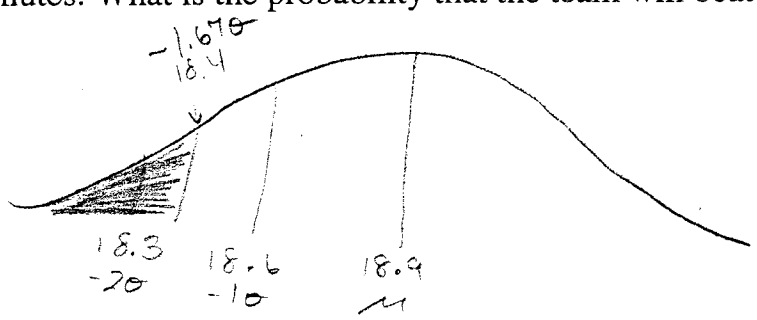

$P(t < 18.4)$

$= P\left(Z < \frac{18.4-18.9}{.3003}\right)$

$= P(Z < -1.67)$

$\boxed{= .0475 = 4.75\%}$

Copyright © 2002 by College Entrance Examination Board. All rights reserved.
Available at apcentral.collegeboard.com.

GO ON TO THE NEXT PAGE.

3. There are 4 runners on the New High School team. The team is planning to participate in a race in which each runner runs a mile. The team time is the sum of the individual times for the 4 runners. Assume that the individual times of the 4 runners are all independent of each other. The individual times, in minutes, of the runners in similar races are approximately normally distributed with the following means and standard deviations.

	Mean	Standard Deviation
Runner 1	4.9	0.15
Runner 2	4.7	0.16
Runner 3	4.5	0.14
Runner 4	4.8	0.15

(a) Runner 3 thinks that he can run a mile in less than 4.2 minutes in the next race. Is this likely to happen? Explain.

With a mean of 4.5 and standard deviation of .14 the probability of Runner 3 running less than 4.2 minutes is the area to the left of $\left(\frac{4.2-4.5}{.14}\right)$ on the z-curve. This is $p(z<-2.1429)$ which equals .0162. This is unlikely to happen.

(b) The distribution of possible team times is approximately normal. What are the mean and standard deviation of this distribution?

The mean is $4.9+4.7+4.5+4.8 = 18.9$ minutes

The s.d. is $\sqrt{(.15)^2+(.16)^2+(.14)^2+(.15)^2} = .3003$ minutes

(c) Suppose the team's best time to date is 18.4 minutes. What is the probability that the team will beat its own best time in the next race?

The probability is the area to the left of $z = \frac{18.4-18.9}{.3003} = -1.665$ on the z-curve. This probability is approximately .143.

Copyright © 2002 by College Entrance Examination Board. All rights reserved.
Available at apcentral.collegeboard.com.

GO ON TO THE NEXT PAGE.