AP® Statistics
2004 Sample Student Responses
Form B

The materials included in these files are intended for noncommercial use by AP teachers for course and exam preparation; permission for any other use must be sought from the Advanced Placement Program®. Teachers may reproduce them, in whole or in part, in limited quantities, for face-to-face teaching purposes but may not mass distribute the materials, electronically or otherwise. This permission does not apply to any third-party copyrights contained herein. These materials and any copies made of them may not be resold, and the copyright notices must be retained as they appear here.

The College Board is a not-for-profit membership association whose mission is to connect students to college success and opportunity. Founded in 1900, the association is composed of more than 4,500 schools, colleges, universities, and other educational organizations. Each year, the College Board serves over three million students and their parents, 23,000 high schools, and 3,500 colleges through major programs and services in college admissions, guidance, assessment, financial aid, enrollment, and teaching and learning. Among its best-known programs are the SAT®, the PSAT/NMSQT®, and the Advanced Placement Program® (AP®). The College Board is committed to the principles of excellence and equity, and that commitment is embodied in all of its programs, services, activities, and concerns.

For further information, visit www.collegeboard.com

Copyright © 2004 College Entrance Examination Board. All rights reserved. College Board, Advanced Placement Program, AP, AP Central, AP Vertical Teams, APCD, Pacesetter, Pre-AP, SAT, Student Search Service, and the acorn logo are registered trademarks of the College Entrance Examination Board. PSAT/NMSQT is a registered trademark of the College Entrance Examination Board and National Merit Scholarship Corporation. Educational Testing Service and ETS are registered trademarks of Educational Testing Service. Other products and services may be trademarks of their respective owners.

For the College Board's online home for AP professionals, visit AP Central at apcentral.collegeboard.com.

A1

STATISTICS
SECTION II
Part A
Questions 1-5

Spend about 65 minutes on this part of the exam.

Percent of Section II grade—75

Directions: Show all your work. Indicate clearly the methods you use, because you will be graded on the correctness of your methods as well as on the accuracy of your results and explanation.

1.

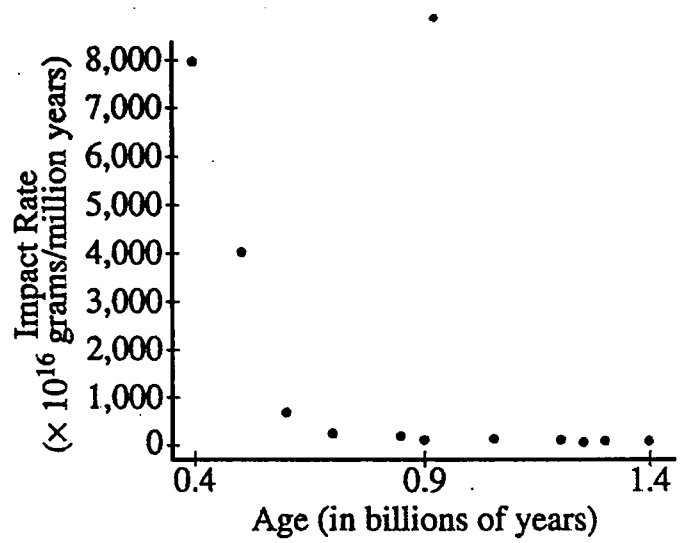

The Earth's Moon has many impact craters that were created when the inner solar system was subjected to heavy bombardment of small celestial bodies. Scientists studied 11 impact craters on the Moon to determine whether there was any relationship between the age of the craters (based on radioactive dating of lunar rocks) and the impact rate (as deduced from the density of the craters). The data are displayed in the scatterplot below.

(a) Describe the nature of the relationship between impact rate and age.

This data predicts that as the age of craters in billions of years increases the impact rate decreases. There appears to be a negative exponential relationship (of the form a^{-x}) with asymptotes on the x and y axis.

GO ON TO THE NEXT PAGE.

Copyright © 2004 by College Entrance Examination Board. All rights reserved.
Visit apcentral.collegeboard.com (for AP professionals) and www.collegeboard.com/apstudents (for AP students and parents).

A2

Prior to fitting a linear regression model, the researchers transformed both impact rate and age by using logarithms. The following computer output and residual plot were produced.

Regression Equation: ln(rate) = 4.82 – 3.92 ln(age)

Predictor	Coef	SE Coef	T	P
Constant	4.8247	0.1931	24.98	0.000
ln(age)	–3.9232	0.4514	–8.69	0.000

S = 0.5977 R-Sq = 89.4% R-Sq (adj) = 88.2%

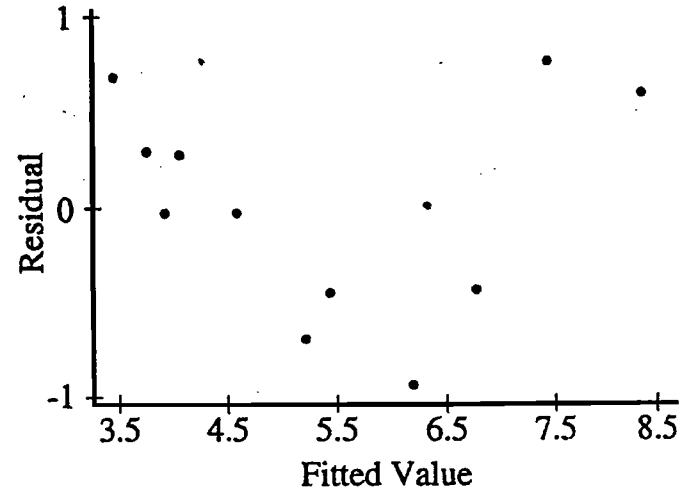

(b) Interpret the value of r^2.

89.4 % of variability in impact rate is acounted for by variation in age, under this logarithmic transformation.

(c) Comment on the appropriateness of this linear regression for modeling the relationship between the transformed variables.

Although the r and r^2 values are strong, .946 and .894 respectively, the residual plot displays a quadratic pattern, leading us to believe that a logarithmic transformation of this linear regression is not appropriate, and that an alternative transformation may be more appropriate.

GO ON TO THE NEXT PAGE.

Copyright © 2004 by College Entrance Examination Board. All rights reserved.
Visit apcentral.collegeboard.com (for AP professionals) and www.collegeboard.com/apstudents (for AP students and parents).

B1

STATISTICS
SECTION II
Part A
Questions 1-5

Spend about 65 minutes on this part of the exam.

Percent of Section II grade—75

Directions: Show all your work. Indicate clearly the methods you use, because you will be graded on the correctness of your methods as well as on the accuracy of your results and explanation.

1.

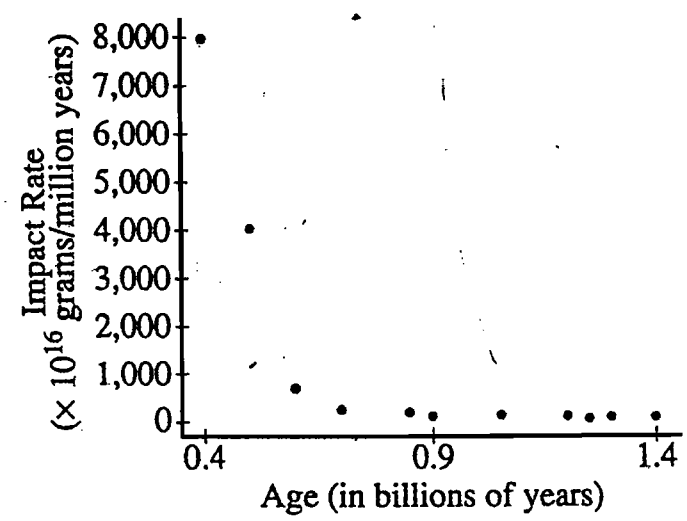

The Earth's Moon has many impact craters that were created when the inner solar system was subjected to heavy bombardment of small celestial bodies. Scientists studied 11 impact craters on the Moon to determine whether there was any relationship between the age of the craters (based on radioactive dating of lunar rocks) and the impact rate (as deduced from the density of the craters). The data are displayed in the scatterplot below.

(a) Describe the nature of the relationship between impact rate and age.

The relationship between impact rate and age seems to be negative. The data points plotted look like a straight line for the ones that have a low impact rate but age is increasing for these points. There is a moderate correlation between the data points.

GO ON TO THE NEXT PAGE.

Copyright © 2004 by College Entrance Examination Board. All rights reserved.
Visit apcentral.collegeboard.com (for AP professionals) and www.collegeboard.com/apstudents (for AP students and parents).

Prior to fitting a linear regression model, the researchers transformed both impact rate and age by using logarithms. The following computer output and residual plot were produced.

B2

Regression Equation: ln(rate) = 4.82 – 3.92 ln(age)

Predictor	Coef	SE Coef	T	P
Constant	4.8247	0.1931	24.98	0.000
ln(age)	–3.9232	0.4514	–8.69	0.000

S = 0.5977 R-Sq = 89.4% R-Sq (adj) = 88.2%

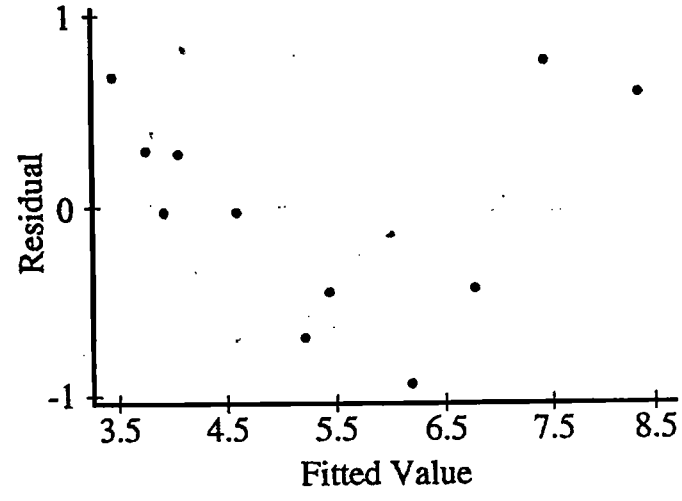

(b) Interpret the value of r^2.

R^2 states that 89.4% of the variability in logarithms of rate is accounted for by the variability in the logarithms of age.

(c) Comment on the appropriateness of this linear regression for modeling the relationship between the transformed variables.

The r for this model is .946 which is a pretty strong correlation however the residuals show a curved pattern which indicates that the data needs to be transformed. Hence, this model is not really appropriate for modelling the relationship between the transformed variables.

GO ON TO THE NEXT PAGE.

Copyright © 2004 by College Entrance Examination Board. All rights reserved.
Visit apcentral.collegeboard.com (for AP professionals) and www.collegeboard.com/apstudents (for AP students and parents).

C1

STATISTICS
SECTION II
Part A
Questions 1-5

Spend about 65 minutes on this part of the exam.

Percent of Section II grade—75

Directions: Show all your work. Indicate clearly the methods you use, because you will be graded on the correctness of your methods as well as on the accuracy of your results and explanation.

1.

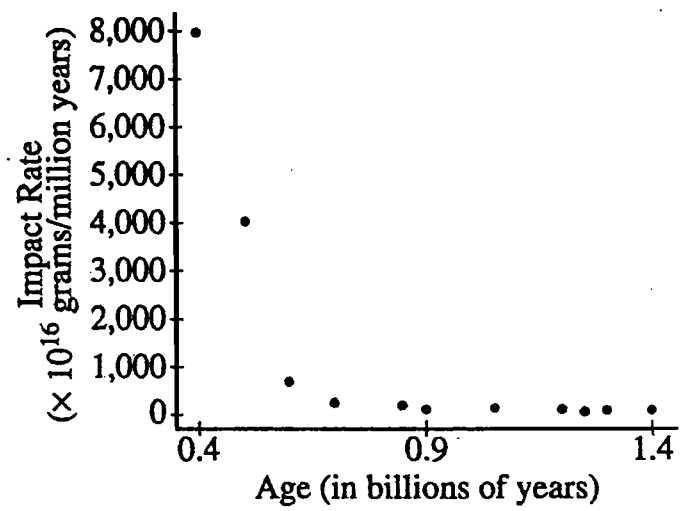

The Earth's Moon has many impact craters that were created when the inner solar system was subjected to heavy bombardment of small celestial bodies. Scientists studied 11 impact craters on the Moon to determine whether there was any relationship between the age of the craters (based on radioactive dating of lunar rocks) and the impact rate (as deduced from the density of the craters). The data are displayed in the scatterplot below.

(a) Describe the nature of the relationship between impact rate and age.

Impact rate and age are negatively associated.
When the age increases, impact rate decreases.
The relationship is moderately strong and negative.
But actually the association is not really linear;
there's a curvature in the pattern, also there are
two obvious outliers.

GO ON TO THE NEXT PAGE.

Copyright © 2004 by College Entrance Examination Board. All rights reserved.
Visit apcentral.collegeboard.com (for AP professionals) and www.collegeboard.com/apstudents (for AP students and parents).

C2

Prior to fitting a linear regression model, the researchers transformed both impact rate and age by using logarithms. The following computer output and residual plot were produced.

Regression Equation: ln(rate) = 4.82 – 3.92 ln(age)

Predictor	Coef	SE Coef	T	P
Constant	4.8247	0.1931	24.98	0.000
ln(age)	–3.9232	0.4514	–8.69	0.000

S = 0.5977 R-Sq = 89.4% R-Sq (adj) = 88.2%

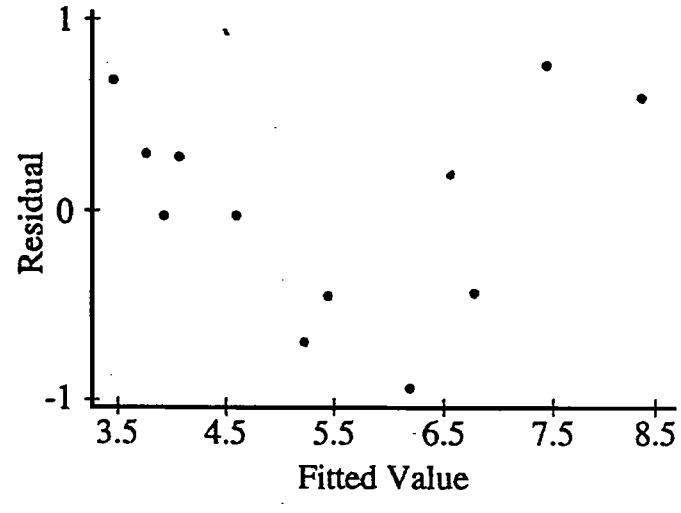

(b) Interpret the value of r^2.

89.4 % of the variability in impact rate is accounted for by the variability in age.

(c) Comment on the appropriateness of this linear regression for modeling the relationship between the transformed variables.

When we look at the residual plot above, we see that there's a curvature in the residual plot. In order to use a linear regression equation, we shouldn't have curves in our residual plot. Therefore I think that linear regression is not really appropriate because of that curvature in the residual plot.

GO ON TO THE NEXT PAGE.

Copyright © 2004 by College Entrance Examination Board. All rights reserved.
Visit apcentral.collegeboard.com (for AP professionals) and www.collegeboard.com/apstudents (for AP students and parents).